Answers

Animal	Number of legs	Number of wings	How does it move?
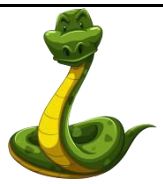	0	2	crawl
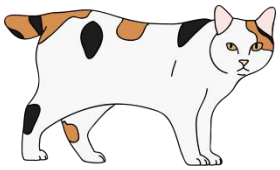	4	0	run
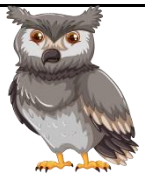	2	2	fly
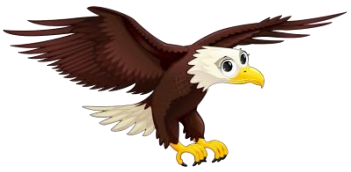	2	2	fly
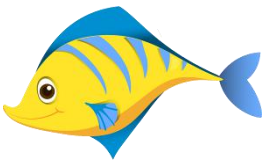	0	0	swim
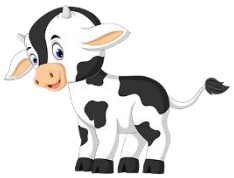	4	0	run
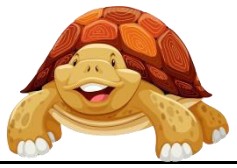	4	0	swim

© www.k5learning.com