Adding with objects

Addition Worksheet

Count / draw circles, read / write numbers and find the sums.

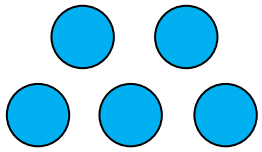	+	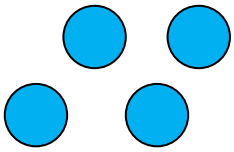	___ + ___ = ___
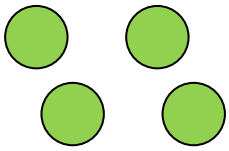	+	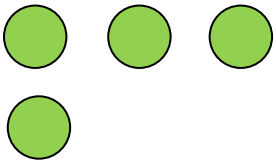	___ + ___ = ___
	+		3 + 3 = ___
	+		1 + 1 = ___
	+		4 + 2 = ___
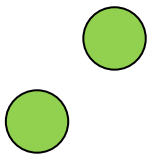	+	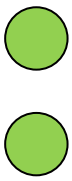	___ + ___ = ___

© www.k5learning.com