Add & subtract by 1's and 2's

Addition and Subtraction Worksheet

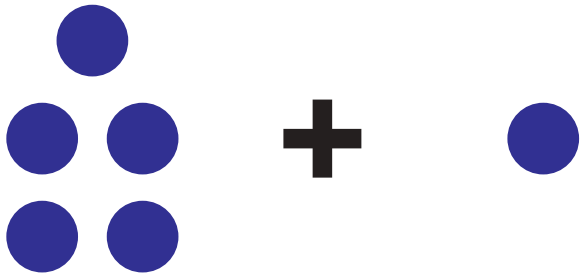

Count the circles. Write the numbers. Find the sum or difference.

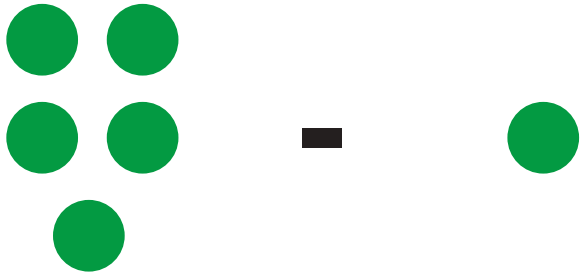

\+

_____ + _____ = _____

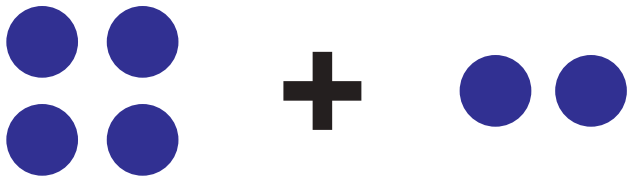

-

_____ - _____ = _____

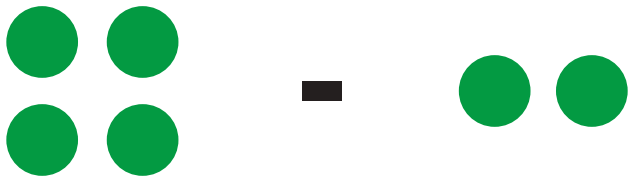

\+

_____ + _____ = _____

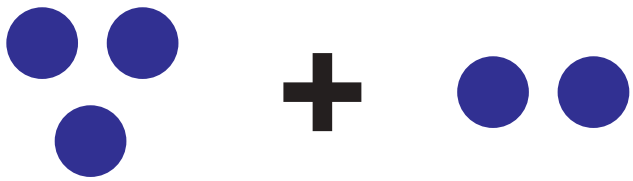

-

_____ - _____ = _____

\+

_____ + _____ = _____

© www.k5learning.com