Subtraction equations

Subtraction Worksheet

Count the circles. Write the numbers and find the difference.

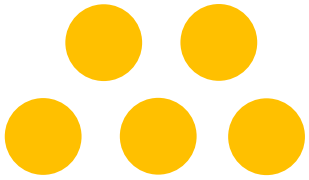 - 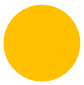 _____ - _____ = _____

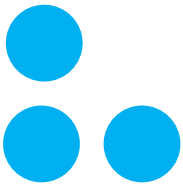 - 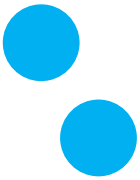 _____ - _____ = _____

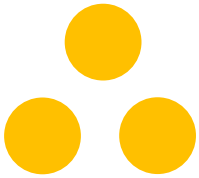 - 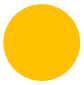 _____ - _____ = _____

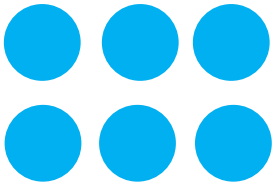 - 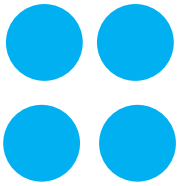 _____ - _____ = _____

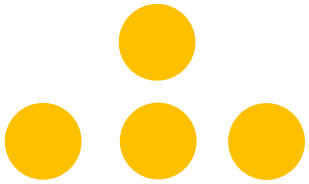 - 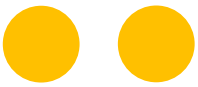 _____ - _____ = _____

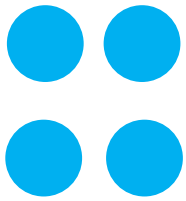 - 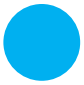 _____ - _____ = _____

© www.k5learning.com