Measuring lengths in centimeters using a ruler

Measurement Worksheet

Measure the following objects using the ruler provided.

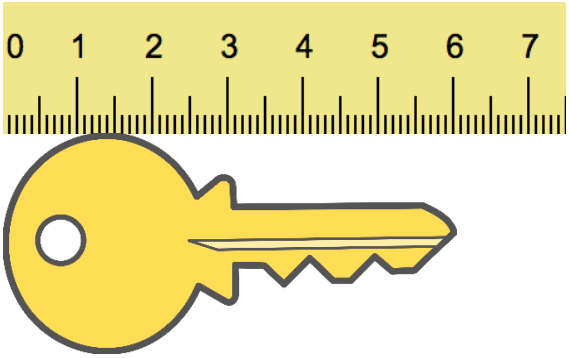

Length: _____ centimeters

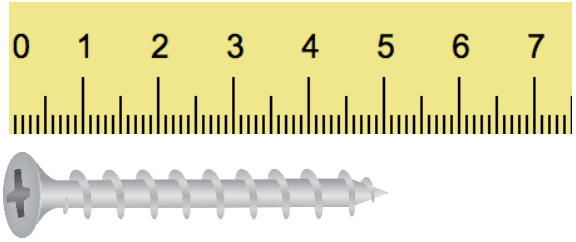

Length: _____ centimeters

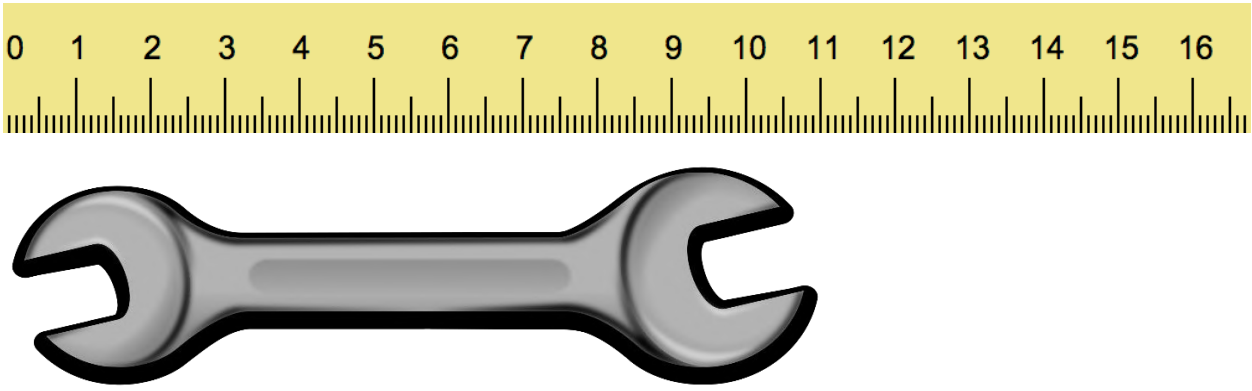

Length: _____ centimeters

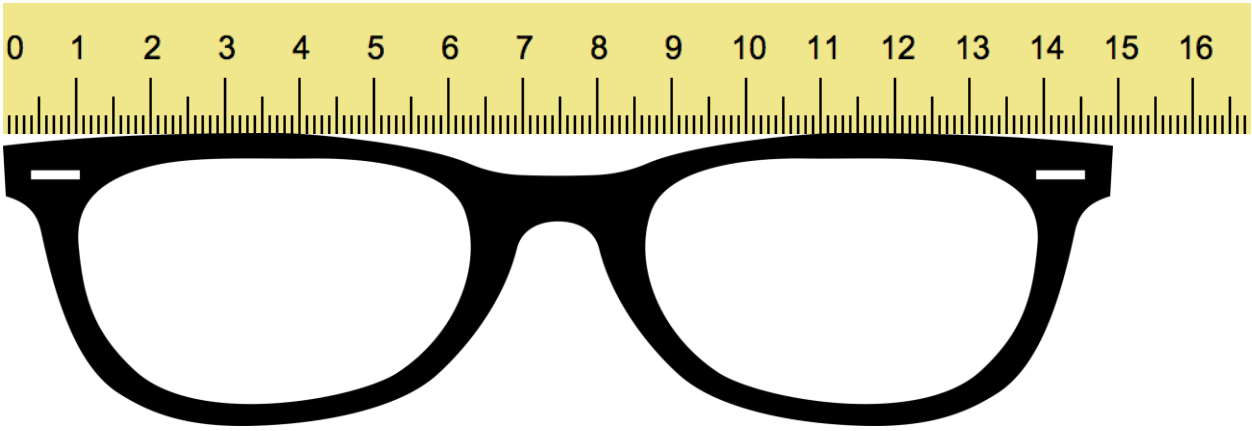

Length: _____ centimeters