# Counting Objects (numbers 1-10)

## Counting Worksheet

Circle the correct number of objects:

Circle 3 hearts

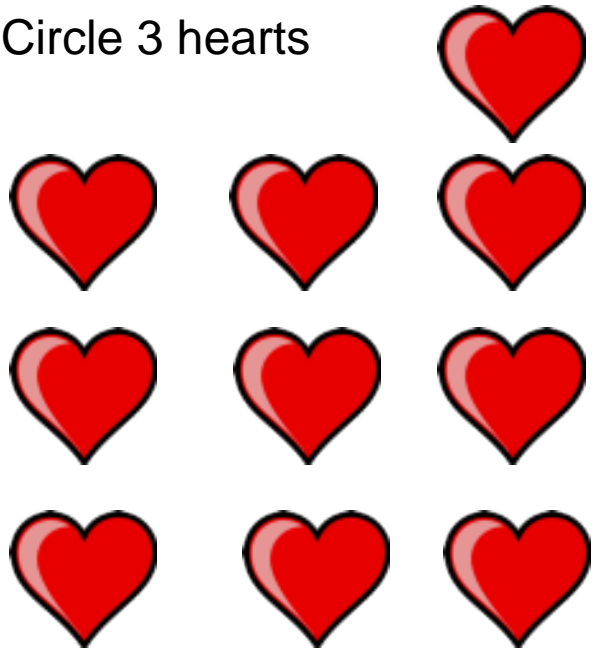

Circle 7 stars

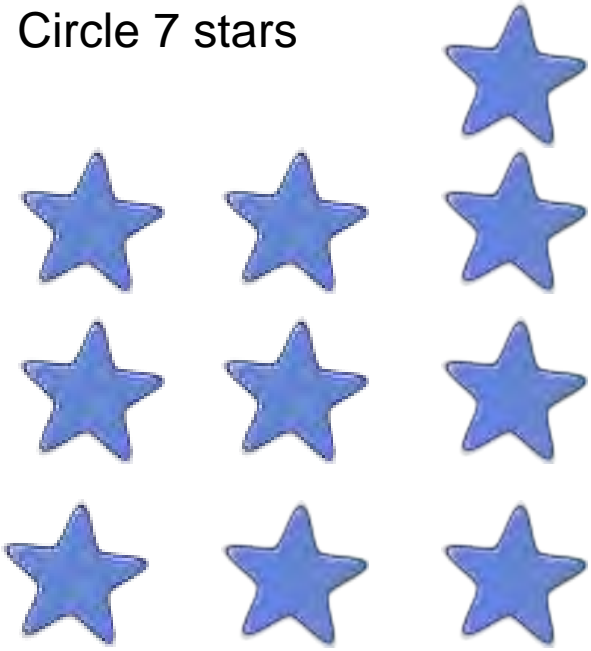

Circle 4 notes

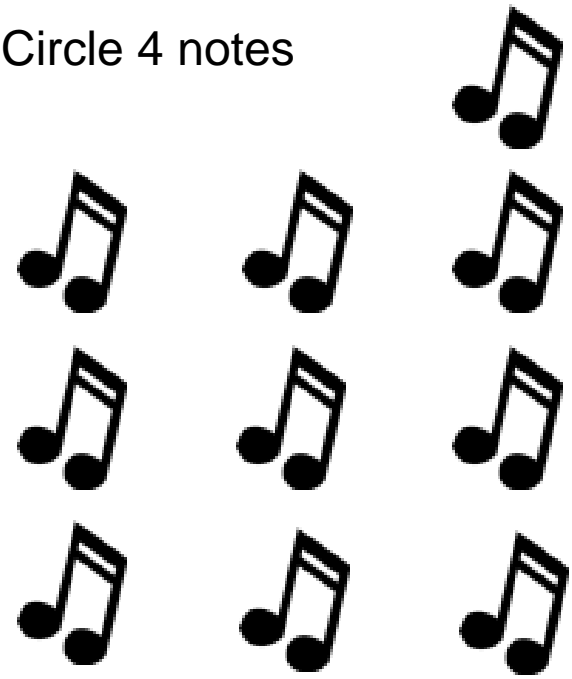

Circle 2 drops

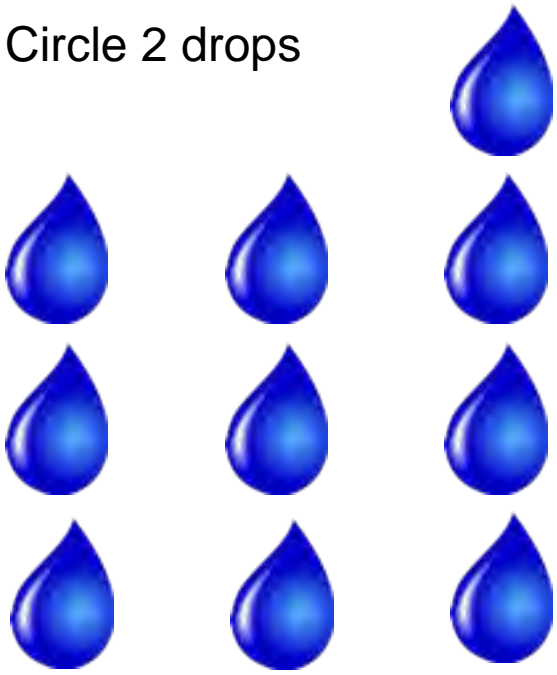