Measuring lengths using a ruler

Measurement Worksheet

Measure the following objects using the ruler provided.

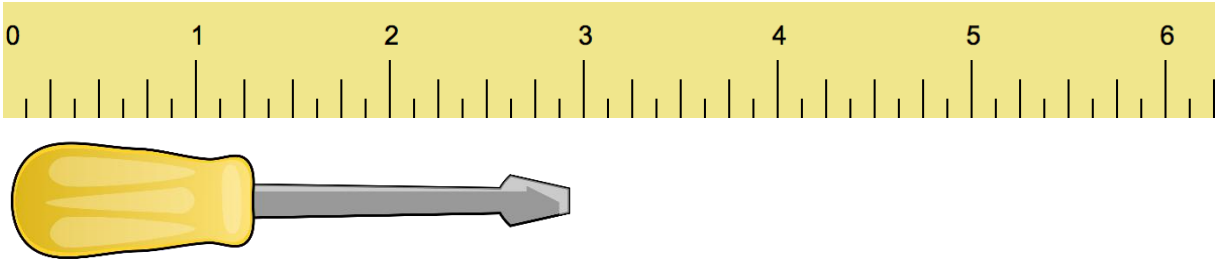

Length: _____ inches

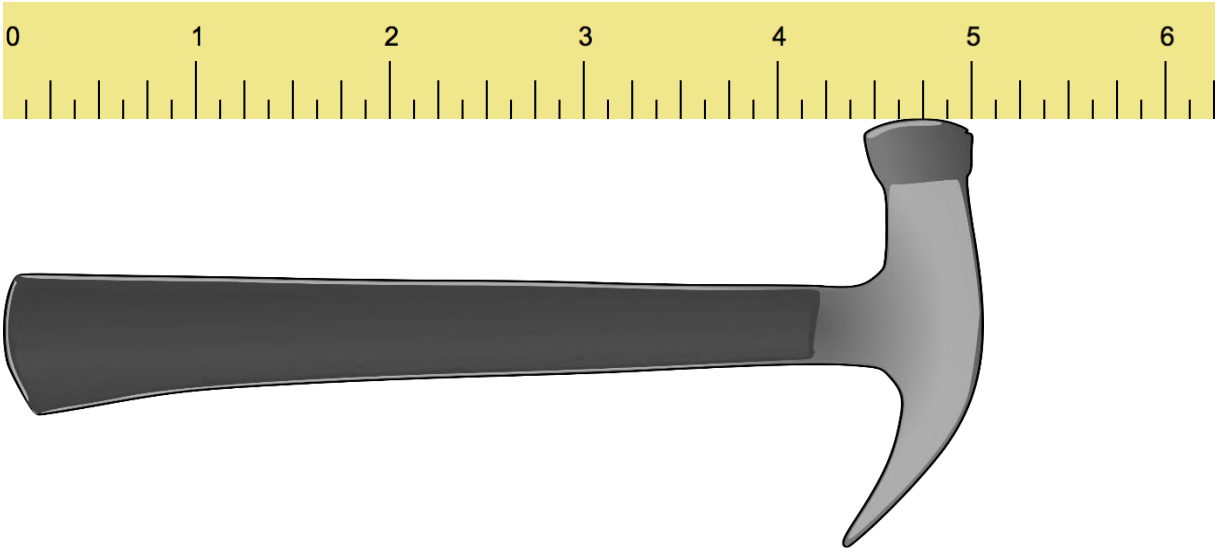

Length: _____ inches

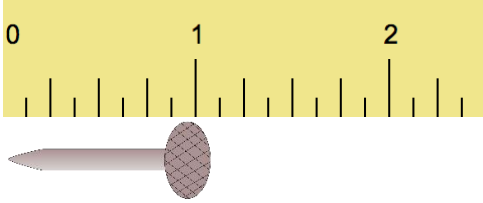

Length: _____ inches

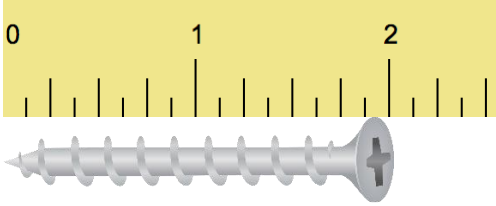

Length: _____ inches