Making 10 with objects

Addition Worksheet

Draw more circles so you have 10 circles. Write the numbers.

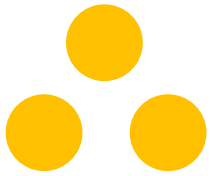	+	3	+	___	=	10
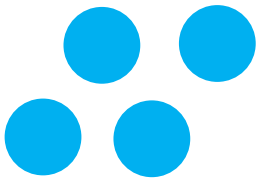	+	4	+	___	=	10
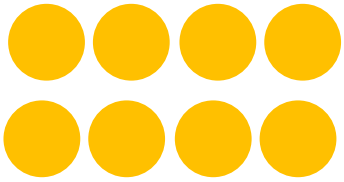	+	8	+	___	=	10
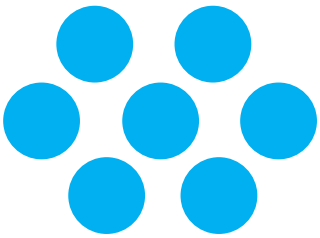	+	7	+	___	=	10
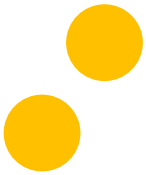	+	2	+	___	=	10
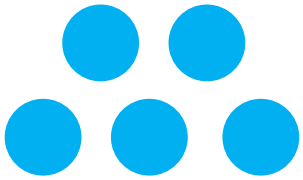	+	5	+	___	=	10

© www.k5learning.com