Answers

Animal	Number of legs	Number of wings	How does it move?
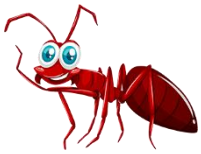	6	0	crawl
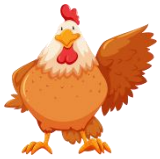	2	2	run
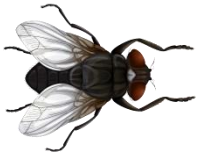	6	2	fly
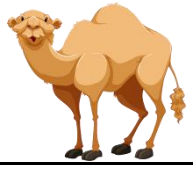	4	0	run
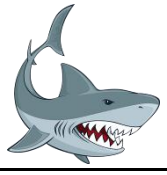	0	0	swim
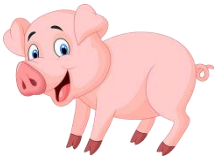	4	0	run
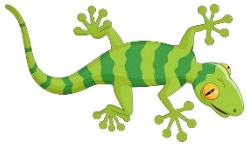	4	0	crawl

© www.k5learning.com