# Measuring lengths in centimeters using a ruler

Measurement Worksheet

Measure the following objects using the ruler provided.

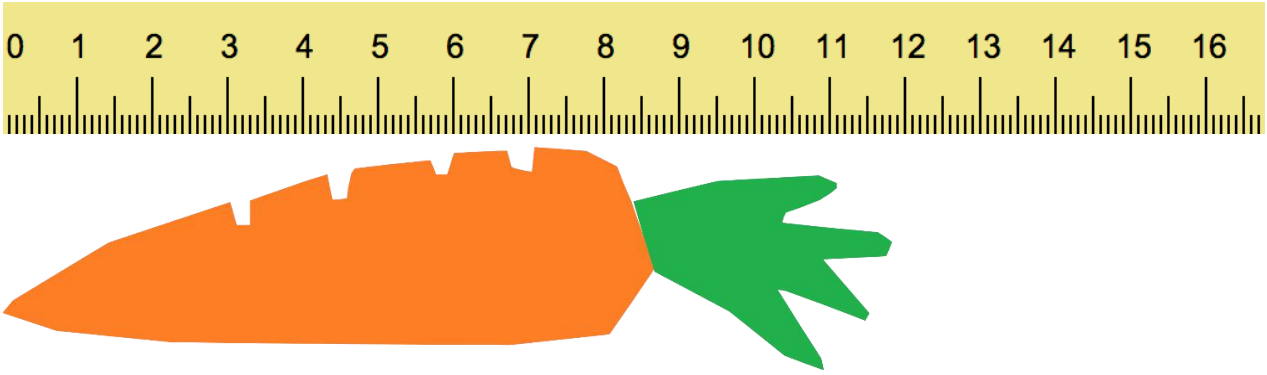


Length: _____ centimeters

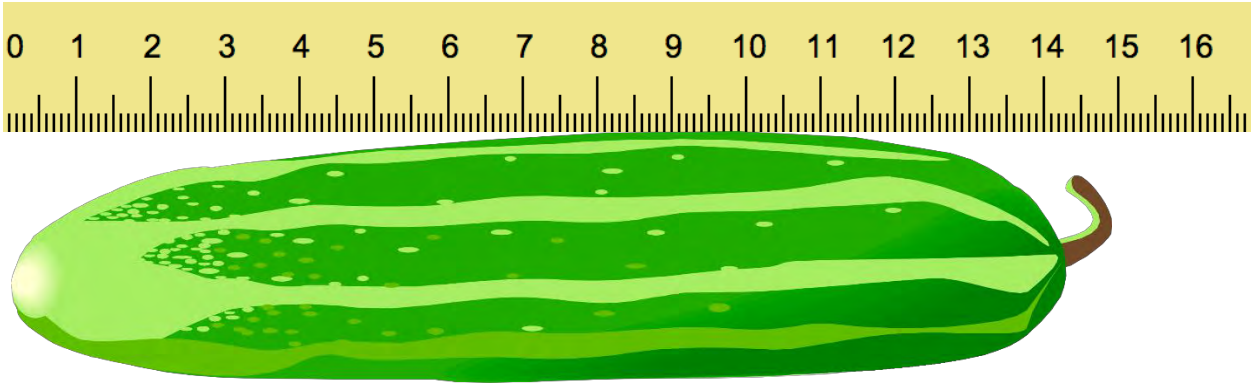


Length: _____ centimeters

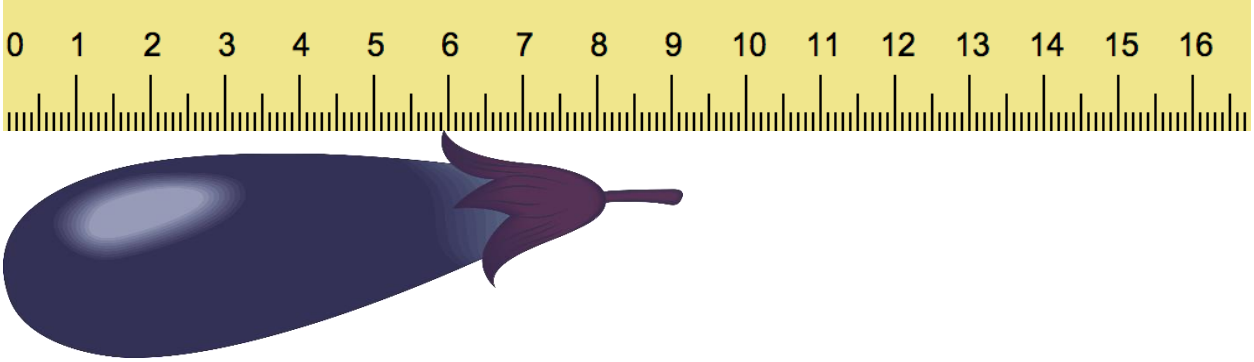


Length: _____ centimeters