Subtraction equations

Subtraction Worksheet

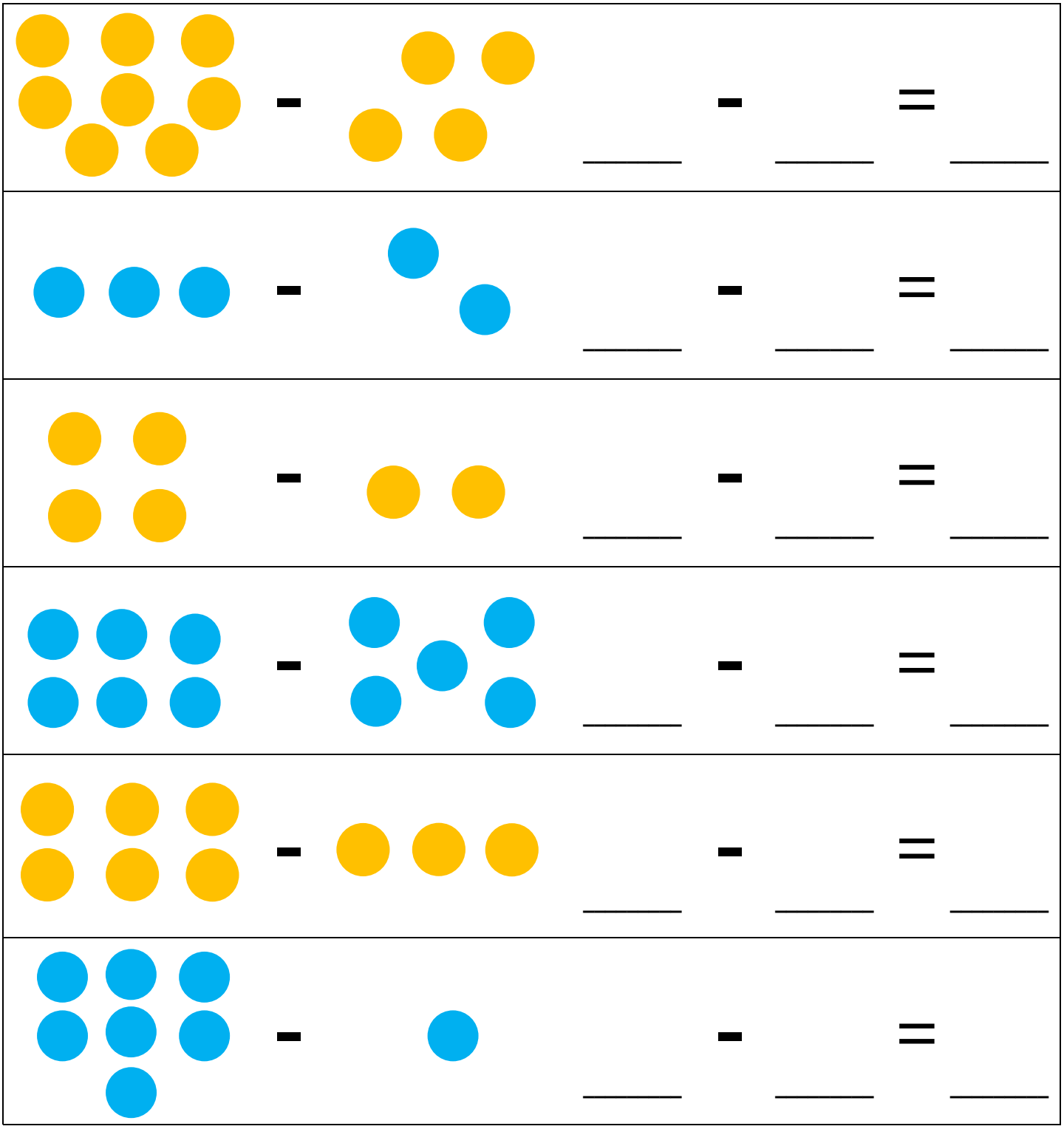

Count the circles. Write the numbers and find the difference.

© www.k5learning.com