Counting money - dimes & quarters

Counting Money Worksheet

Add the coins.

1) 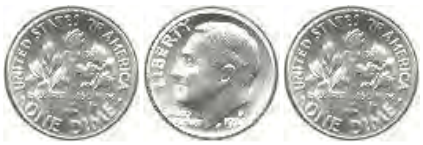 = 30¢

2) 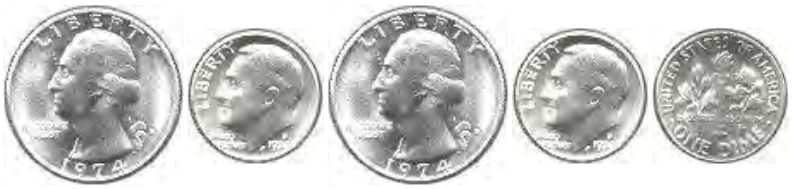 = 80¢

3) 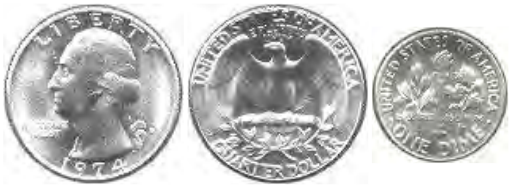 = 60¢

4) 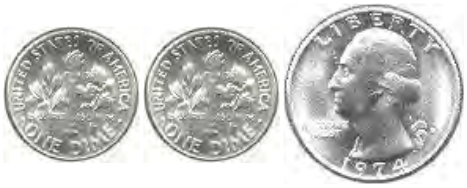 = 45¢

5) 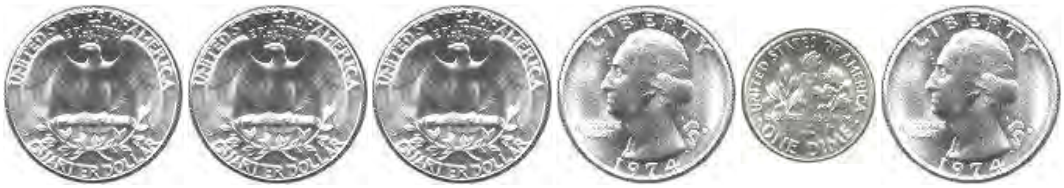 = 135¢

6) 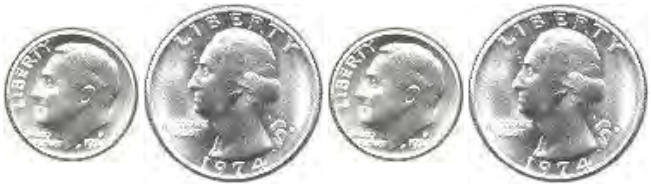 = 70¢