


Reading Bar Charts

Graphing Worksheet

Read the bar graph and answer the questions.


Insects




How many of each insect ?.....



Bugs _____?



Spiders _____?



Bees _____?



Ants _____?